Electrical Theory

Mathematics Review

PJM State & Member Training Dept.

Objectives

By the end of this presentation the Learner should be able to:

- Use the basics of trigonometry to calculate the different components of a right triangle
- Compute Per-Unit Quantities
- Identify the two components of Vectors

Right Triangles

Mathematics Review

- To be able to understand basic AC power concepts, a familiarization with the relationships between the angles and sides of a right triangle is essential

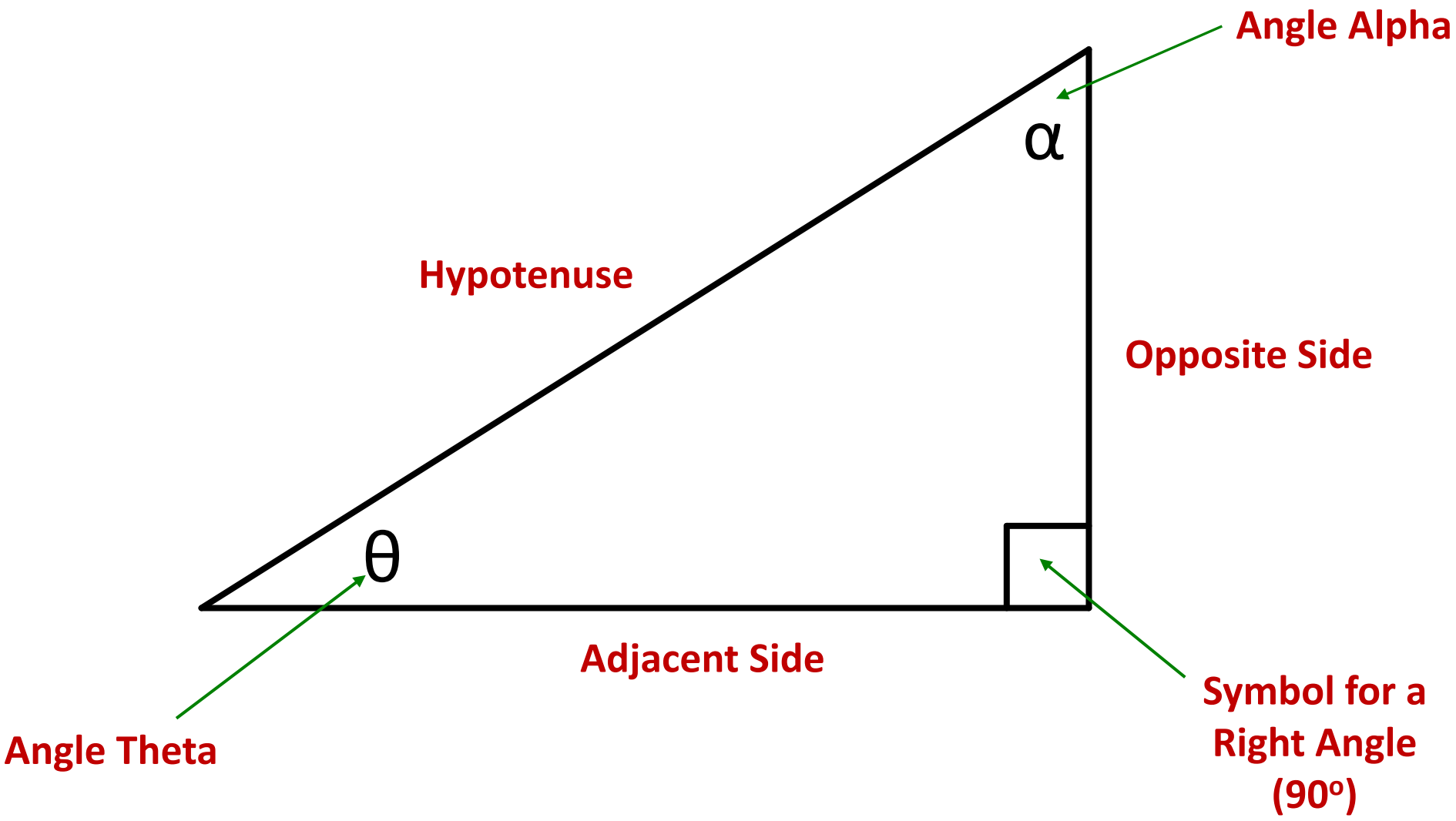

- A right triangle is defined as a triangle in which one of the three angles is equal to 90°

Mathematics Review

Mathematics Review

- Given the lengths of two sides of a right triangle, the third side can be determined using the Pythagorean Theorem

$$\textbf{Hypotenuse}^2 = \textbf{Opposite}^2 + \textbf{Adjacent}^2$$

Example:

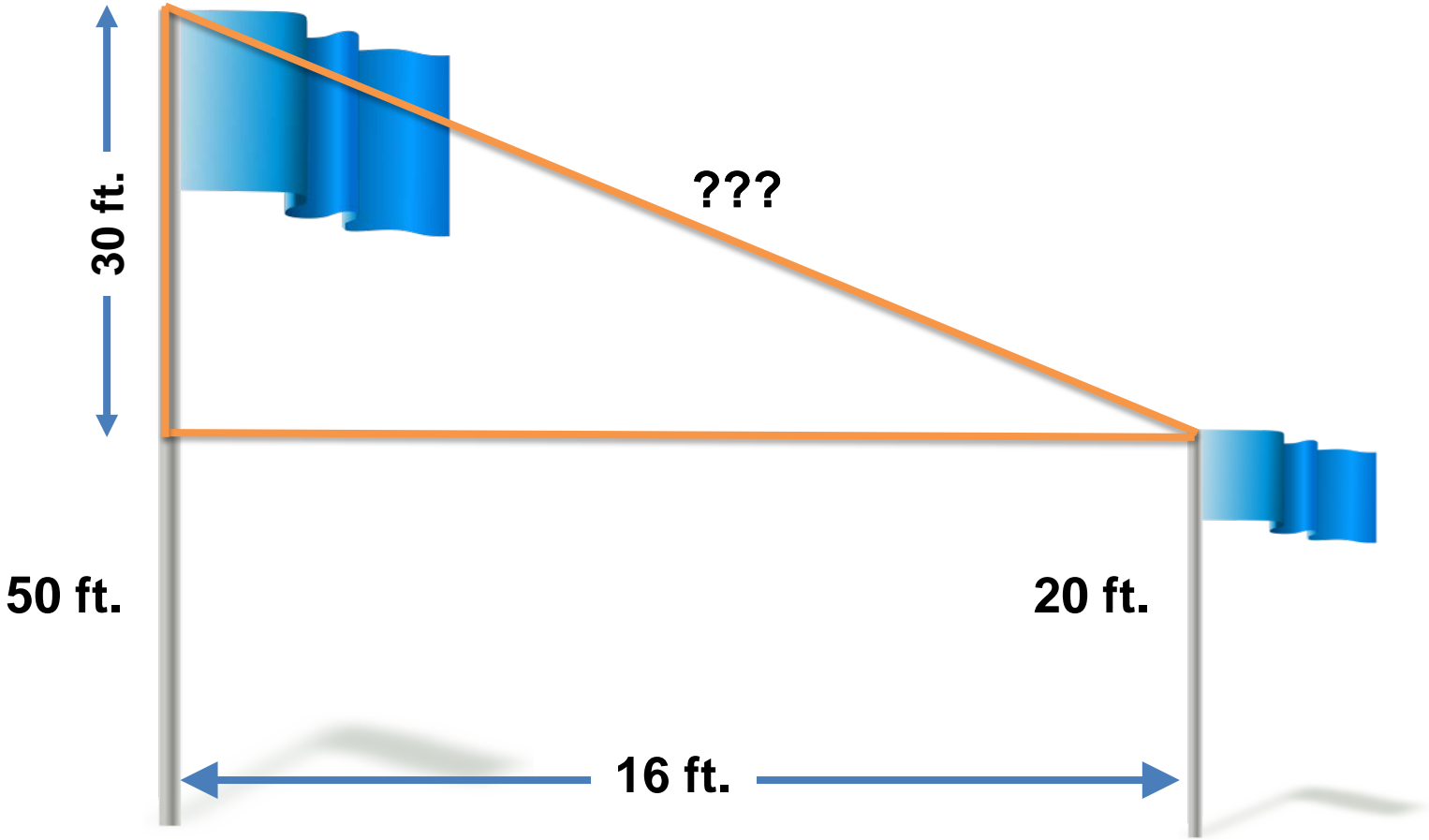

A rope stretches from the top of one pole 50 feet high to the top of another pole 20 feet high, standing 16 feet away.

How long is the rope?

Example:

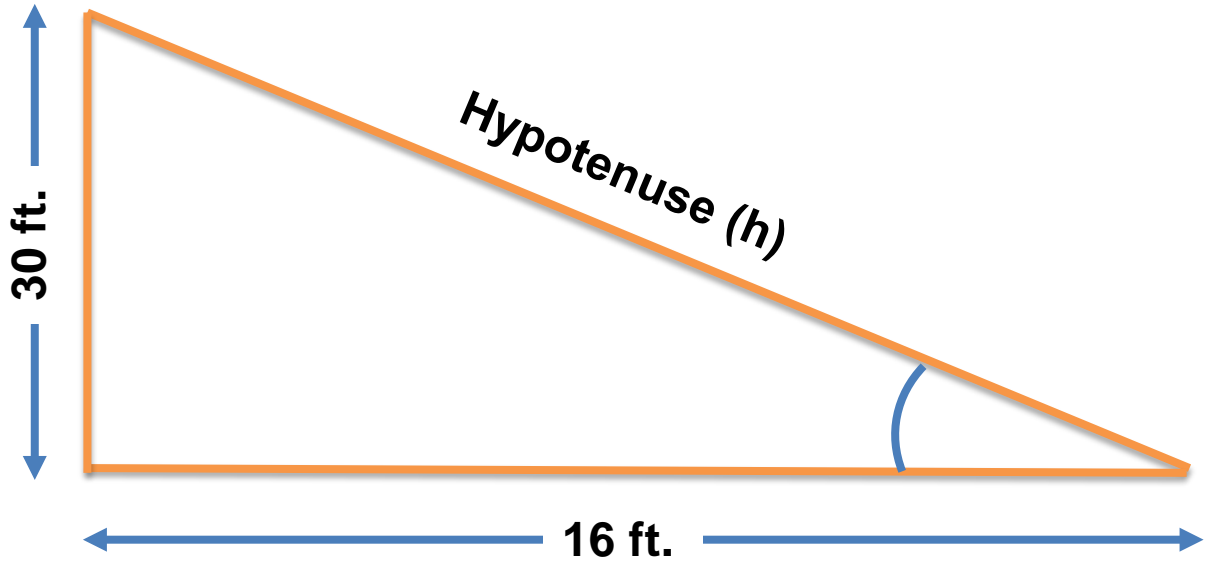

$$h^2 = a^2 + o^2$$
$$h^2 = 16^2 + 30^2$$
$$h^2 = 256 + 900$$
$$h^2 = 1156$$
$$h = \sqrt{1156}$$
$$h = 34$$

Mathematics Review

- Once the sides are known, the next step in solving the right triangle is to determine the two unknown angles of the right triangle
- All of the angles of any triangle always add up to 180°
- In solving a right triangle, the remaining two unknown angles must add up to 90°
- Basic trigonometric functions are needed to solve for the values of the unknown angles

Trigonometry

Mathematics Review

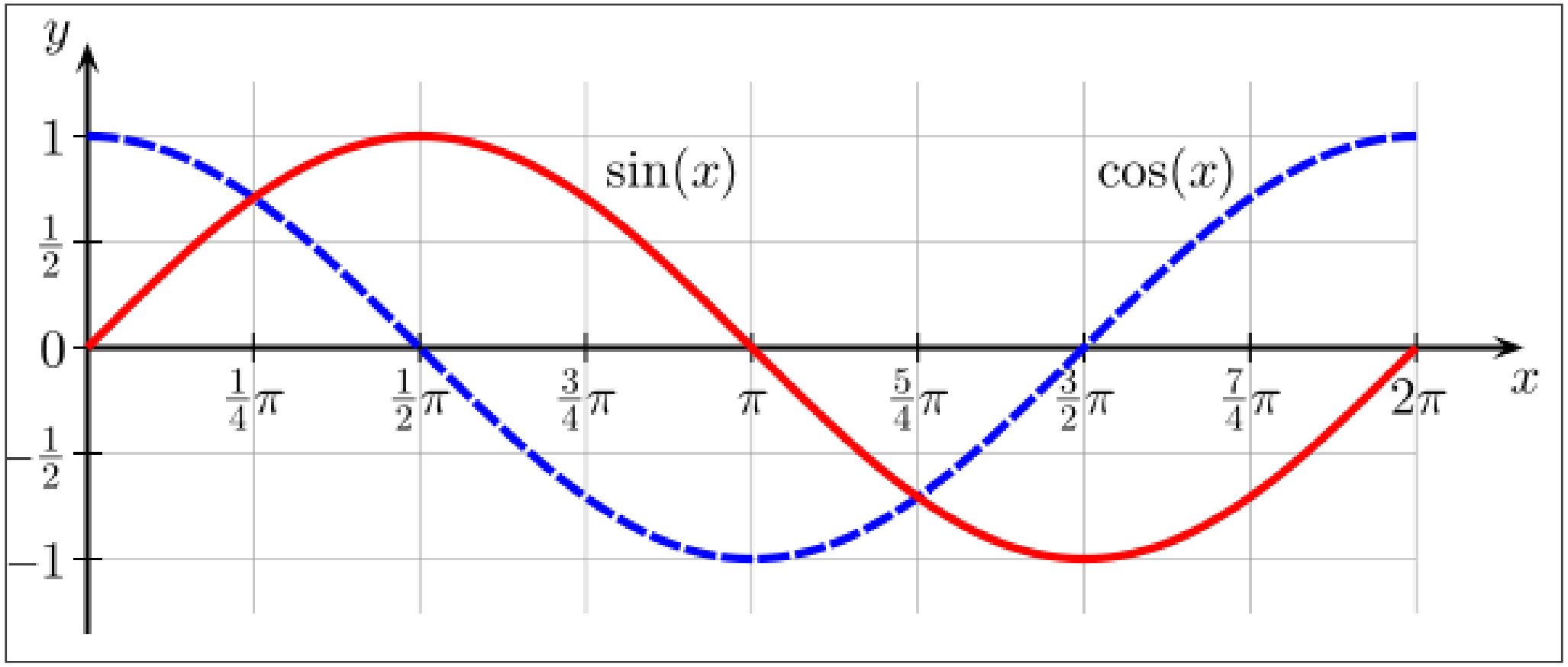

- The sine function is a periodic function in that it continually repeats itself

Mathematics Review

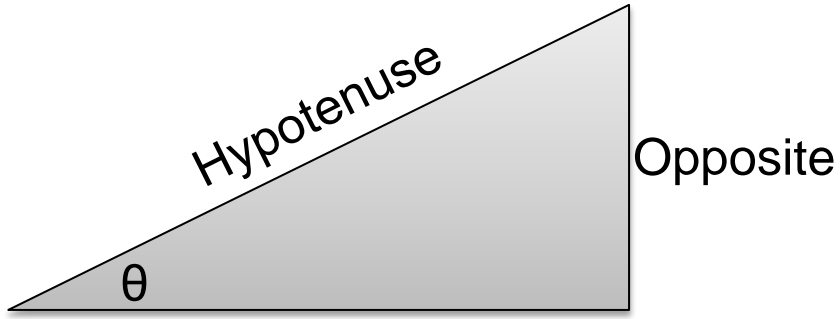

- In order to solve right triangles, it is necessary to know the value of the sine function between 0° and 90°
- Sine of either of the unknown angles of a right triangle is the ratio of the length of the opposite side to the length of the hypotenuse

SIN θ = Opposite Side / Hypotenuse

Mathematics Review

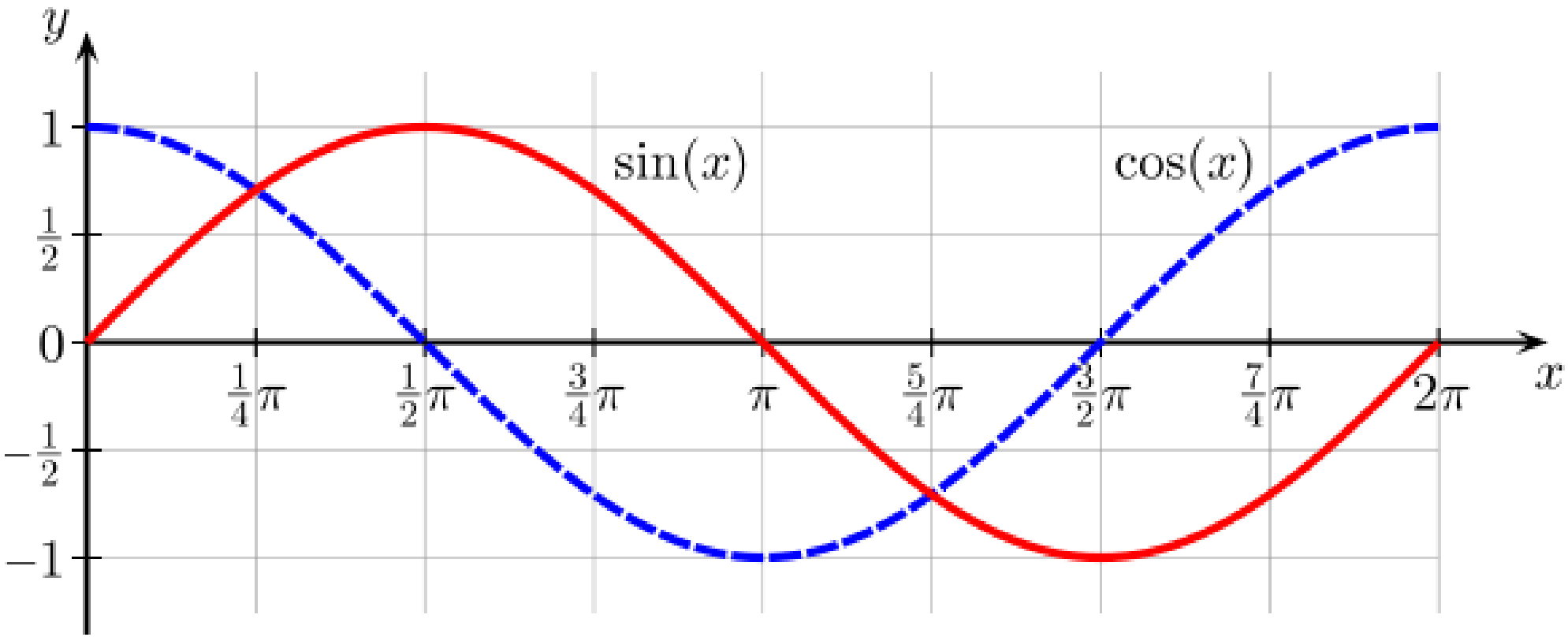

- Cosine function is a periodic function that is identical to the sine function except that it leads the sine function by 90°

Mathematics Review

- As an example, the cosine function at 0° is 1 whereas the sine function does not reach the value of 1 until 90°

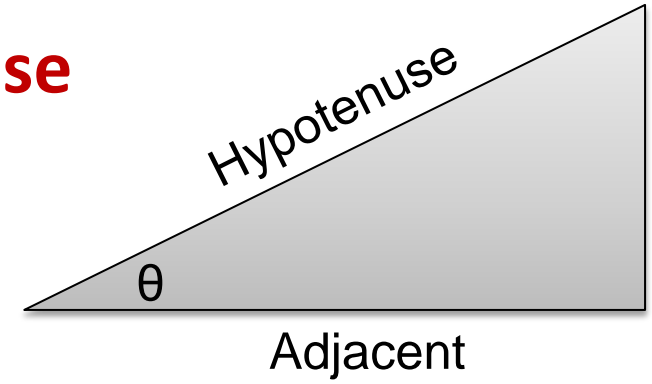

- Cosine function of either of the unknown angles of a right triangle is the ratio of the length of the adjacent side to the length of the hypotenuse

COS θ = Adjacent Side / Hypotenuse

Mathematics Review

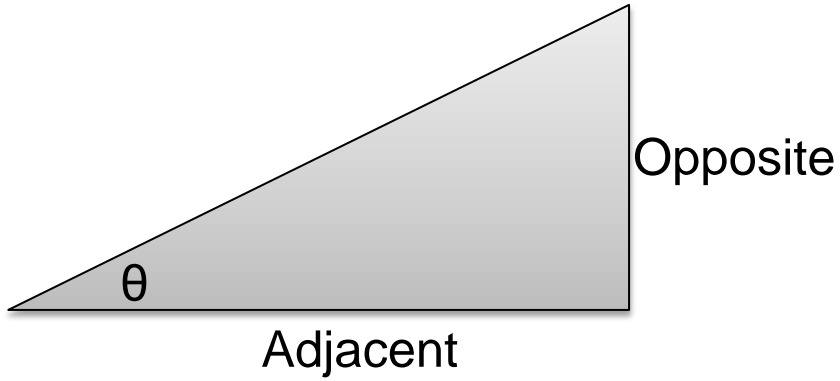

- The tangent function of either of the unknown angles of a right triangle is the ratio of the length of the opposite side to the length of the adjacent side

TAN θ = Opposite Side / Adjacent Side

Mathematics Review

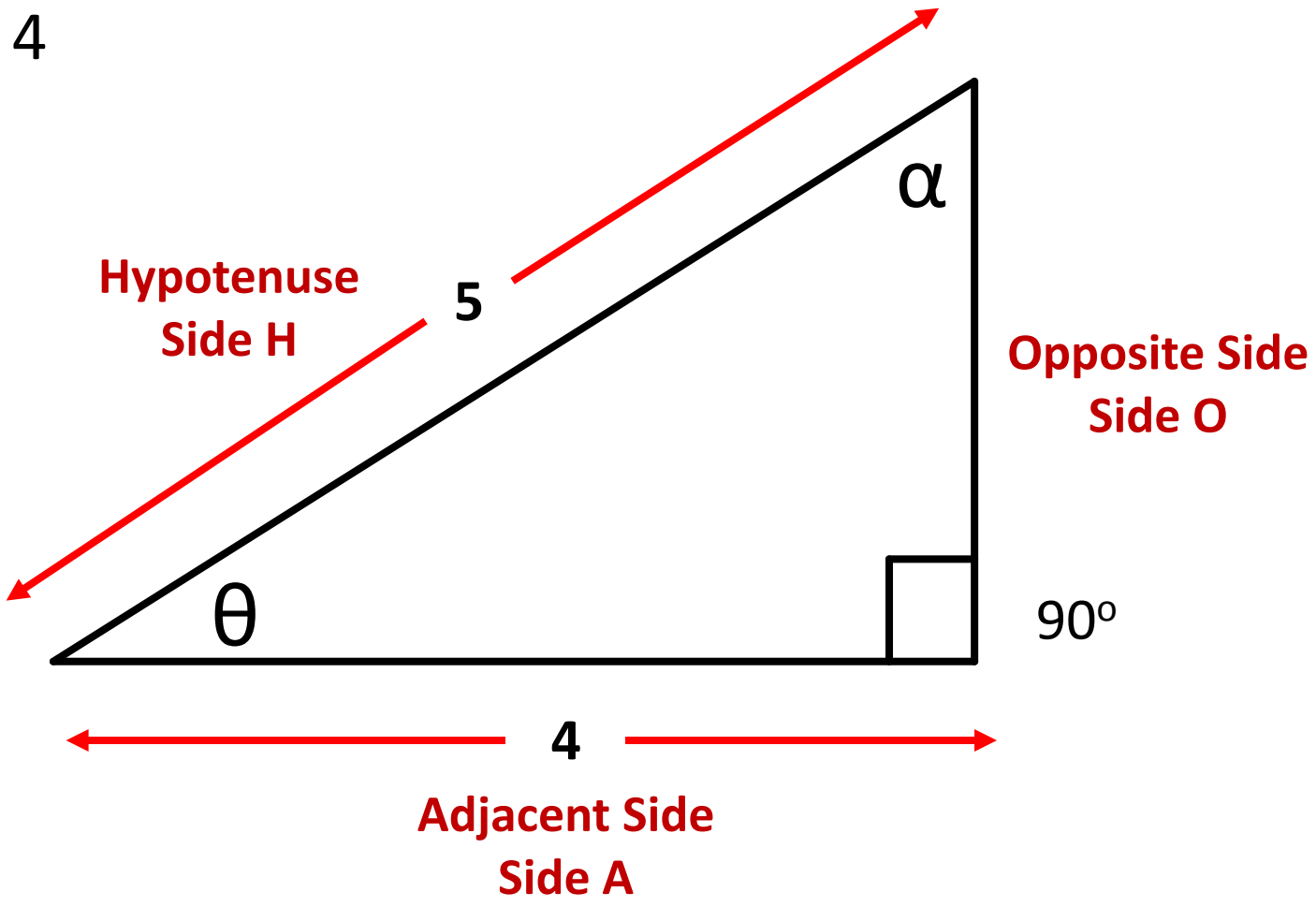

Example:

- Given: Side H = 5, Side A = 4
- Find: Side O, Angle θ and Angle α

Mathematics Review

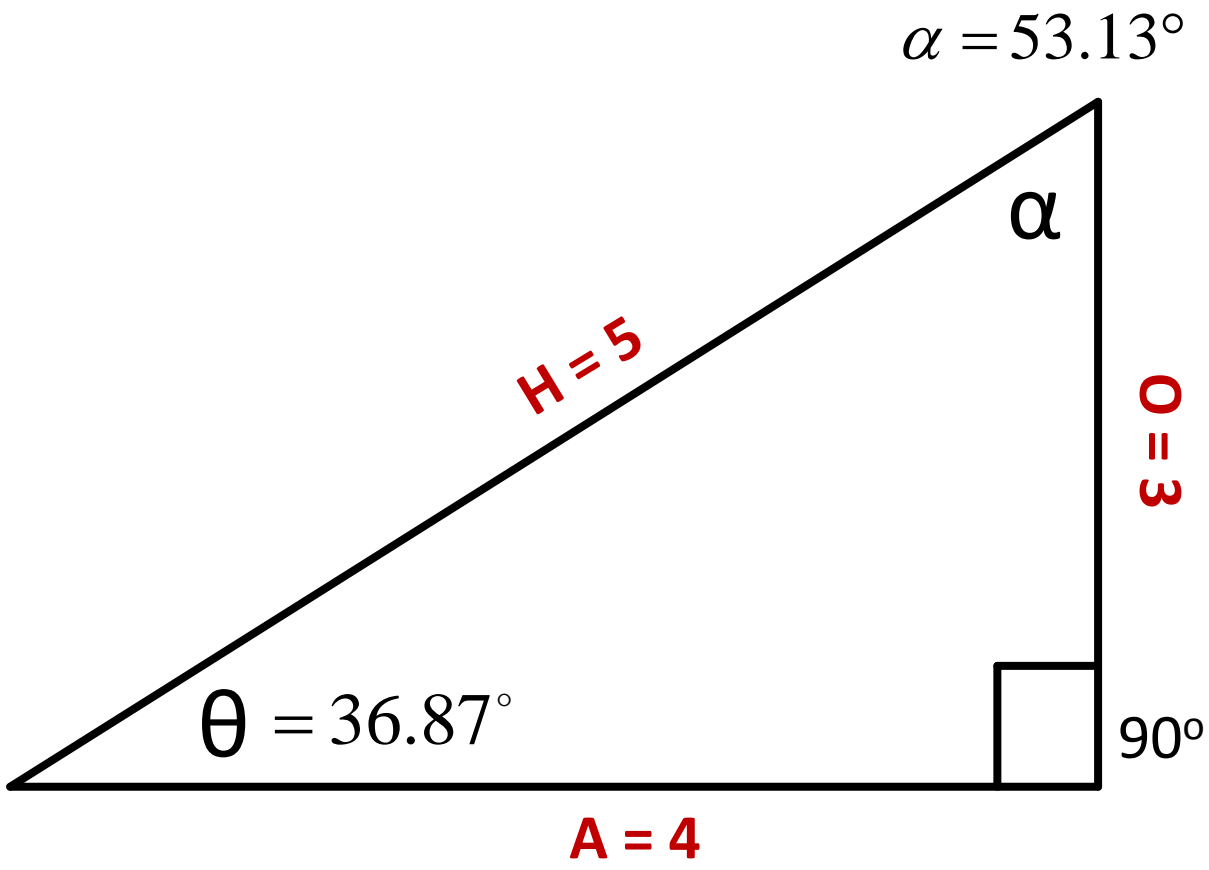

- Find Side O: $H^2 = A^2 + O^2$

$$25 = 16 + O^2$$

$$25 - 16 = O^2$$

$$\sqrt{25-16} = O$$

$$O = \sqrt{9} = 3$$

- Find θ: $\cos\theta = \frac{A}{H} = \frac{4}{5} = .8$

$$\cos^{-1}(.8) = 36.87^\circ$$

- Find α: $180^\circ - 90^\circ - 36.87^\circ = 53.13^\circ$

Answer Questions 1-3

PJM State & Member Training Dept.

Question 1

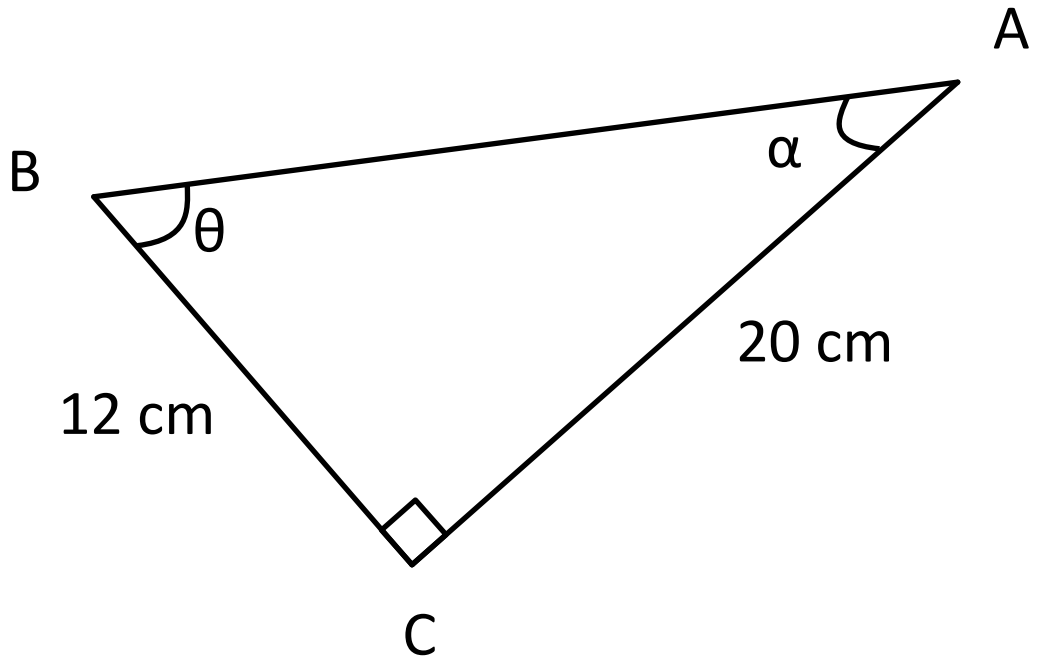

Calculate the value of the hypotenuse and the angle θ in the following triangle

Question 1

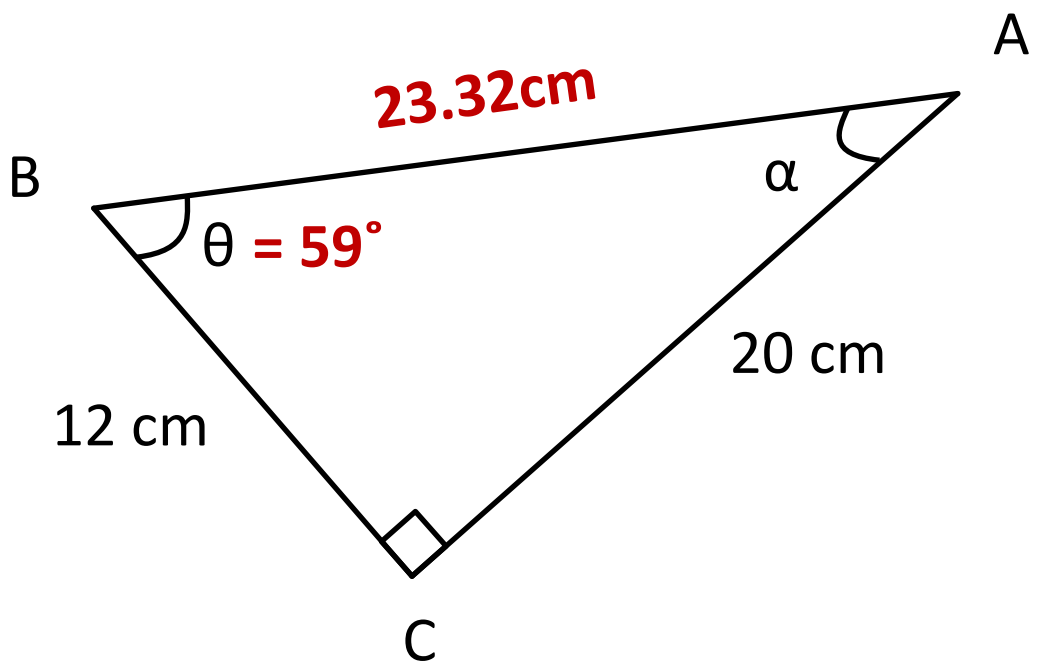

- Answer

$$H = \sqrt{O^2 + A^2}$$

$$H = \sqrt{12^2 + 20^2}$$

$$H = \sqrt{144 + 400}$$

$$H = \sqrt{544} = 23.32cm$$

$$\tan\theta = \frac{opposite}{adjacent}$$

$$\tan\theta = \frac{O}{A}$$

$$\tan\theta = \frac{20cm}{12cm}$$

$$\tan\theta = 1.667$$

$$\theta = \tan^{-1}(1.667) = 59°$$

Question 2

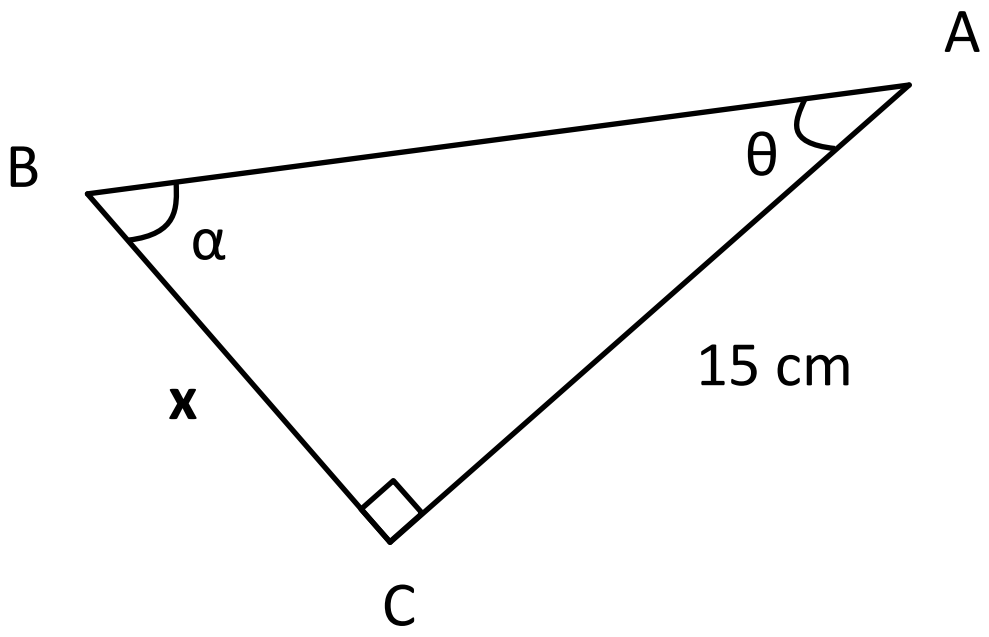

Calculate the length of the side x, given that tan θ = 0.4

Question 2

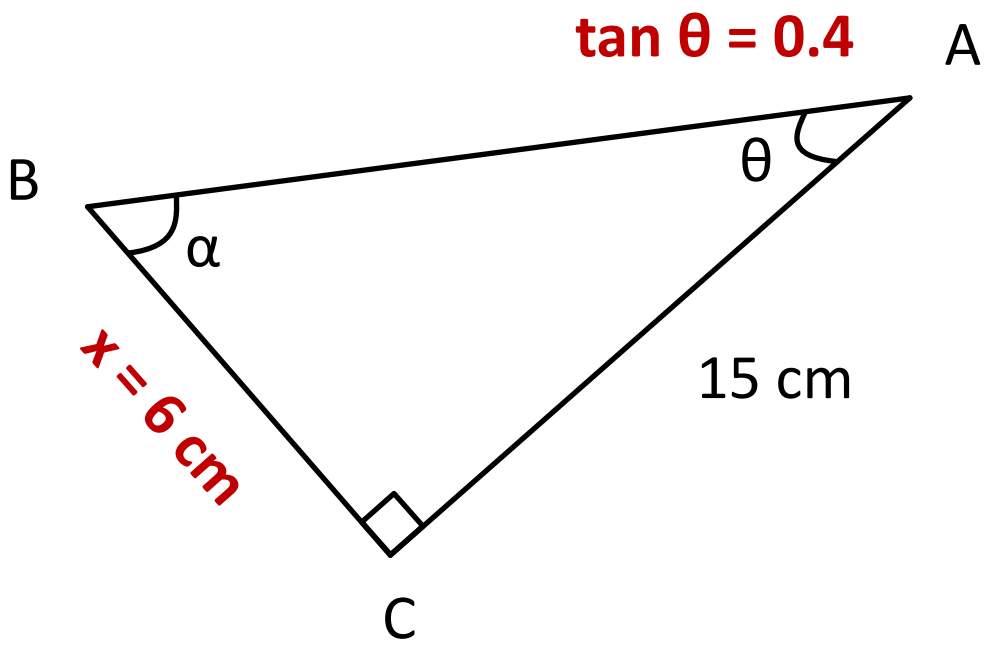

- Answer

$$\tan\theta = \frac{opposite}{adjacent}$$

$$0.4 = \frac{x}{15}$$

$$x = (0.4)(15)$$

$$x = 6cm$$

Question 3

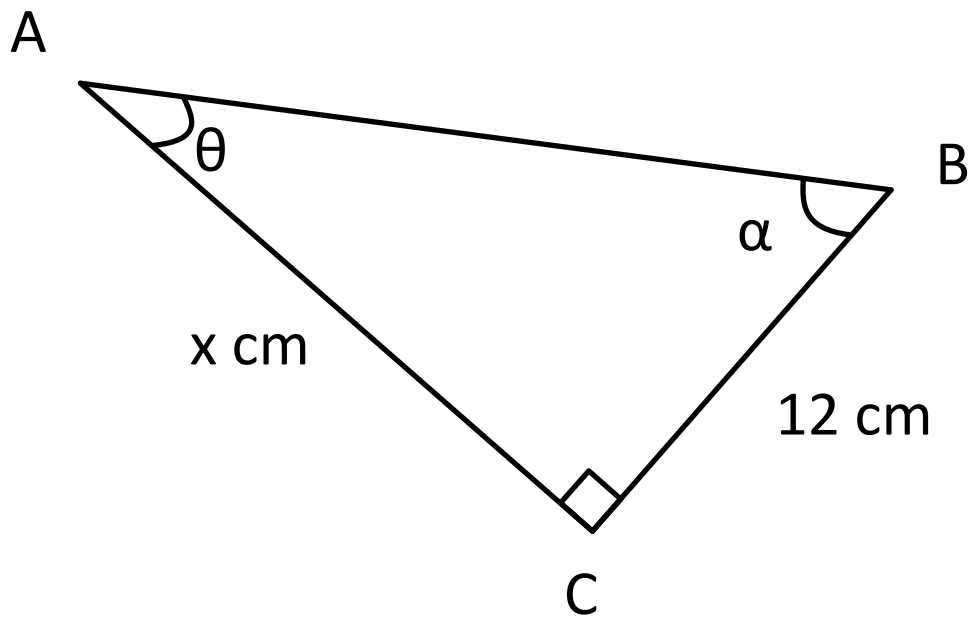

Calculate the length of the side *x*, given that sin θ = 0.6

Question 3

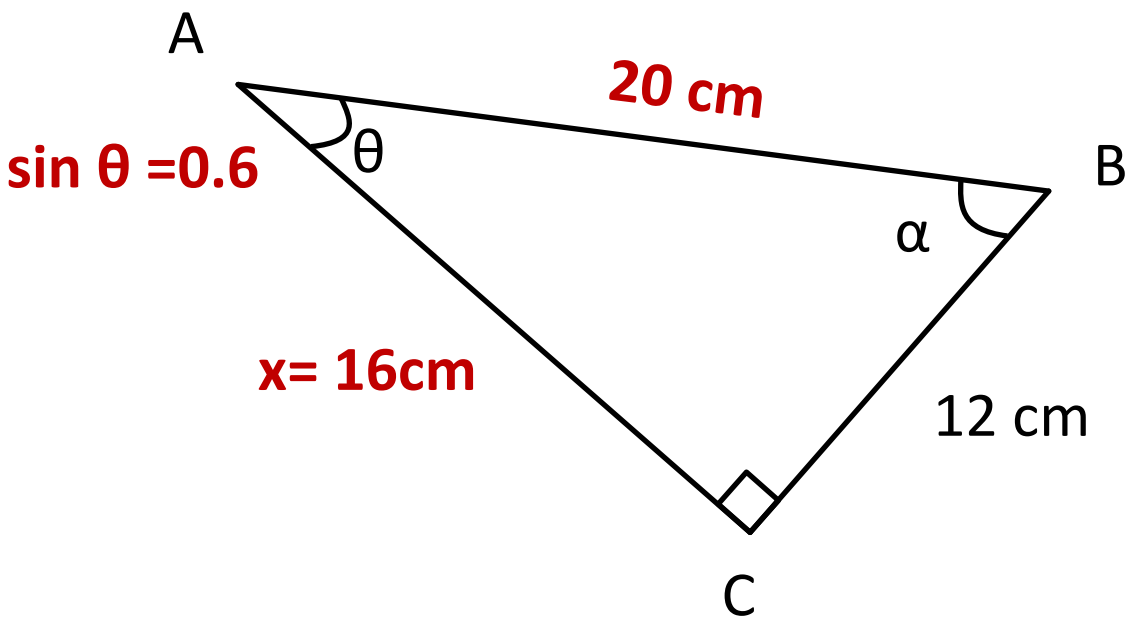

- Answer

$$\sin\theta = \frac{opposite}{hypotenuse}$$

$$0.6 = \frac{12}{H}$$

$$H = \frac{12}{0.6}$$

$$H = 20cm$$

$$x = \sqrt{H^2 - A^2}$$

$$x = \sqrt{20^2 - 12^2}$$

$$x = \sqrt{400 - 144}$$

$$x = \sqrt{256} = 16cm$$

Per-Unit Quantities

Mathematics Review

- Ratios play an important part in estimating power system performance
  - Relationship between two quantities as a fraction
  - Used when the relationship of two pairs of values is the same, and one of two similarly related values is known
    - Example: if you can drive 120 miles in 2 hours, how many miles could you drive in 8 hours?

$$\frac{120\ miles}{2\ hours} = \frac{X\ miles}{8\ hours} = \frac{120\ miles(8\ \cancel{hours})}{2\ \cancel{hours}} = \frac{X\ miles\ (8\ \cancel{hours})}{\cancel{8\ hours}} = \quad 480\ miles$$

Mathematics Review

- Quantities on the power system are often specified as a percentage or a per-unit of their base or nominal value
  - Makes it easier to see where a system value is in respect to its base value
  - How it compares between different parts of the system with different base values
  - Allow for a dispatcher to view the system and quickly obtain a feel for the voltage profile

Mathematics Review

- Assume that, at a certain substation, the voltage being measured is 510 kV on the 500 kV system. What is its per-unit value with respect to the nominal voltage?

Base or nominal voltage = 500 kV

Measured voltage = 510 kV

510 kV / 500 kV = <u>1.02 per-unit</u> or 102%

Mathematics Review

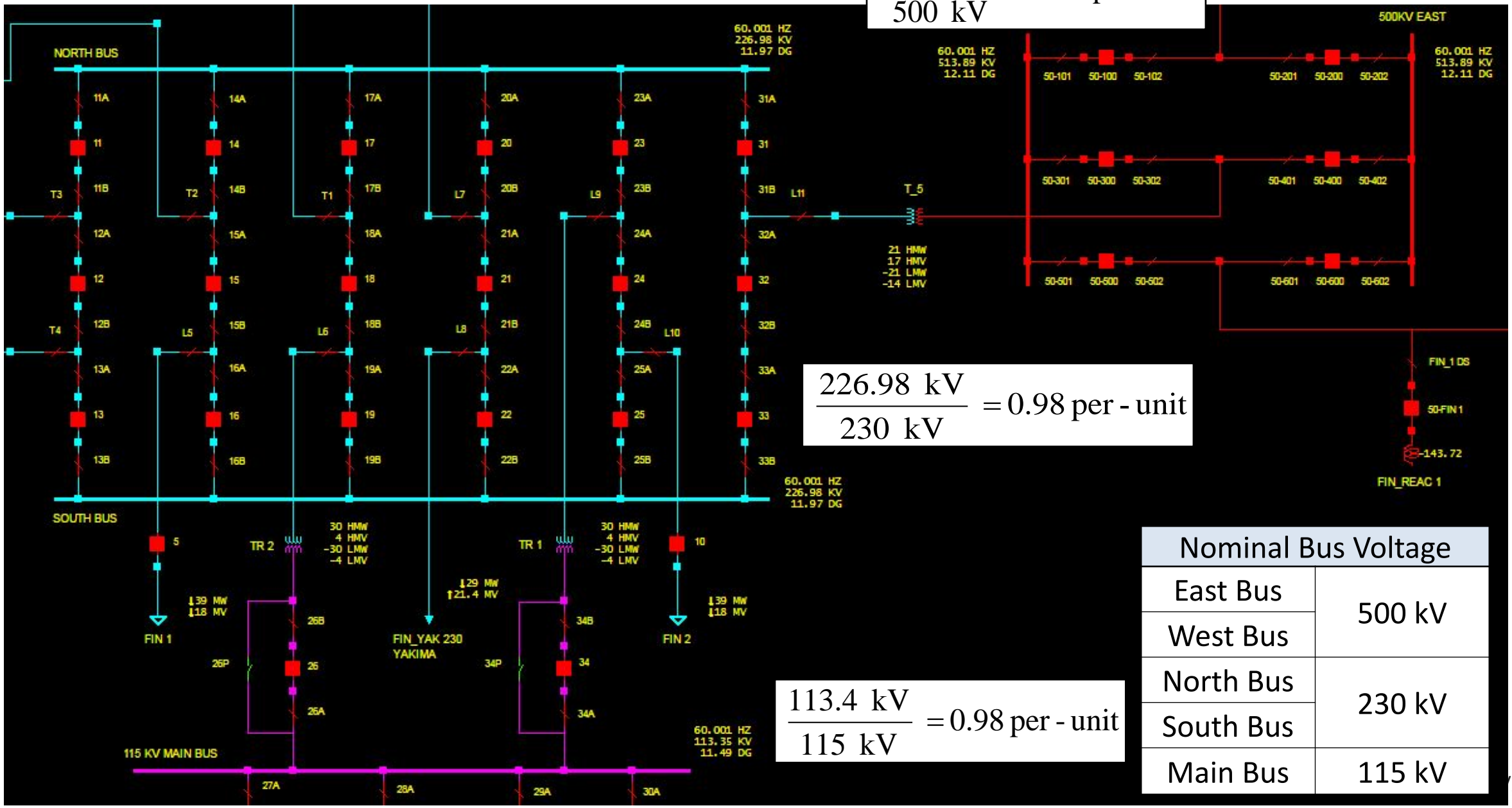

$$\frac{513.9\ \text{kV}}{500\ \text{kV}} = 1.03\ \text{per-unit}$$

$$\frac{226.98\ \text{kV}}{230\ \text{kV}} = 0.98\ \text{per-unit}$$

$$\frac{113.4\ \text{kV}}{115\ \text{kV}} = 0.98\ \text{per-unit}$$

Nominal Bus Voltage	
East Bus	500 kV
West Bus	
North Bus	230 kV
South Bus	
Main Bus	115 kV

Answer Questions 4 and 5

PJM State & Member Training Dept.

Question 4

- Assume that the loss of a 1000 MW generating unit will typically result in a 0.2 Hz dip in system frequency
- Estimate the frequency dip for the loss of an 800 MW generating unit

Mathematics Review

$$\frac{0.2Hz}{1000MW} = \frac{(x)Hz}{800MW}$$

$$\frac{0.2Hz}{1000MW} = \frac{(x)Hz}{\cancel{800MW}}$$

$$\frac{(0.2Hz)(800\cancel{MW})}{1000\cancel{MW}} = (x)Hz$$

$$x = \frac{160Hz}{1000} = .16Hz$$

Question 5

- Assume that the loss of a 500 MW generating unit will typically result in a 0.3 Hz dip in system frequency.
- Estimate the frequency dip for the loss of an 300 MW generating unit.

Mathematics Review

$$\frac{0.3Hz}{500MW} = \frac{(x)Hz}{300MW}$$

$$\frac{0.3Hz}{500MW} = \frac{(x)Hz}{\cancel{300MW}}$$

$$\frac{(300\cancel{MW})(0.3Hz)}{500\cancel{MW}} = (x)Hz$$

$$x = \frac{90Hz}{500} = .18Hz$$

Vectors

Vectors

- A vector is alternative way to represent a sinusoidal function with amplitude, and phase information
- Vectors are usually written in bold with an arrow over the top of the letter, ($\vec{\mathbf{A}}$)
- A vectors length represents magnitude
- A vectors direction represents the phase angle
- Example: 10

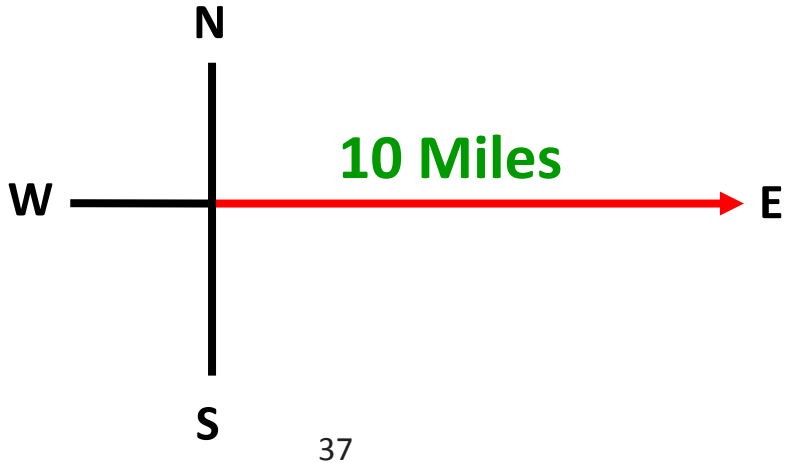

miles east

Vectors

- Horizontal line to the right is positive; horizontal line to the left is negative
- Vertical line going up is positive; vertical line going down is negative
- Arrowhead on the end away from the point of origin indicates the direction of the vector and is called the displacement vector
- Vectors can go in any direction in space

Vectors

- The difference between a scalar quantity and a vector:
  a) A scalar quantity is one that can be described with a single number, including any units, giving its size or magnitude
  b) A vector quantity is one that deals inherently with both magnitude and direction

Answer Questions 6 & 7

PJM State & Member Training Dept.

Conceptual Question 6

- There are places where the temperature is $+20^{o}$ C at one time of the year and -20° C at another time.
- Do the plus and minus signs that signify positive and negative temperatures imply that temperature is a vector quantity?

Question 7

Which of the following statements, if any, involves a vector?

a) I walked two miles along the beach

b) I walked two miles due north along the beach

c) A ball fell off a cliff and hit the water traveling at 17 miles per hour

d) A ball fell off a cliff and traveled straight down 200 feet

e) My bank account shows a negative balance of -25 dollars

Vectors

- When adding vectors, the process must take into account both the magnitude and direction of the vectors
- When adding two vectors, there is always a resultant vector, R, and the addition is written as follows:

$$\vec{\mathbf{R}} = \vec{\mathbf{A}} + \vec{\mathbf{B}}$$

Vectors

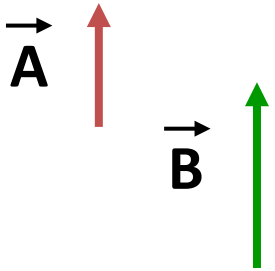

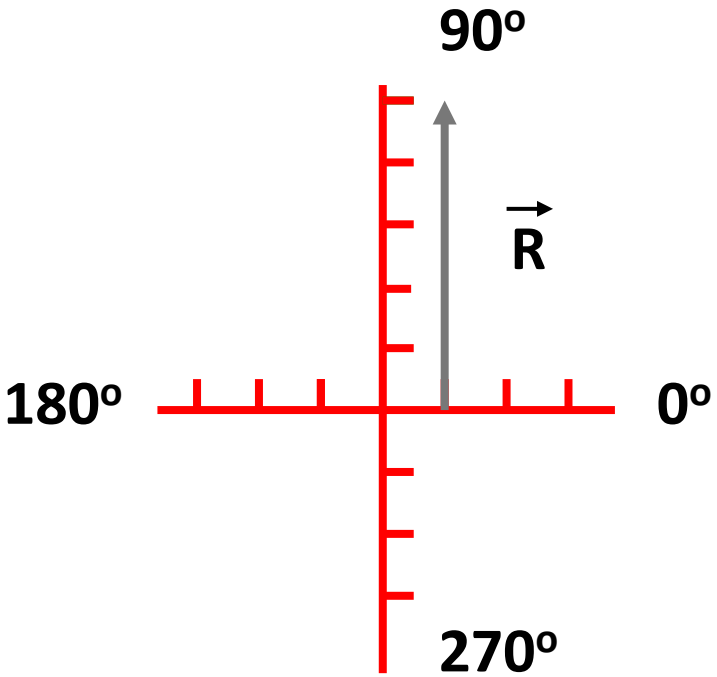

Example: Adding vectors in the same direction

- Vector A has a length of 2 and a direction of 90°
- Vector B has a length of 3 and a direction of 90°

Vectors

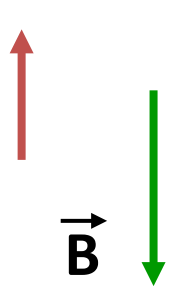

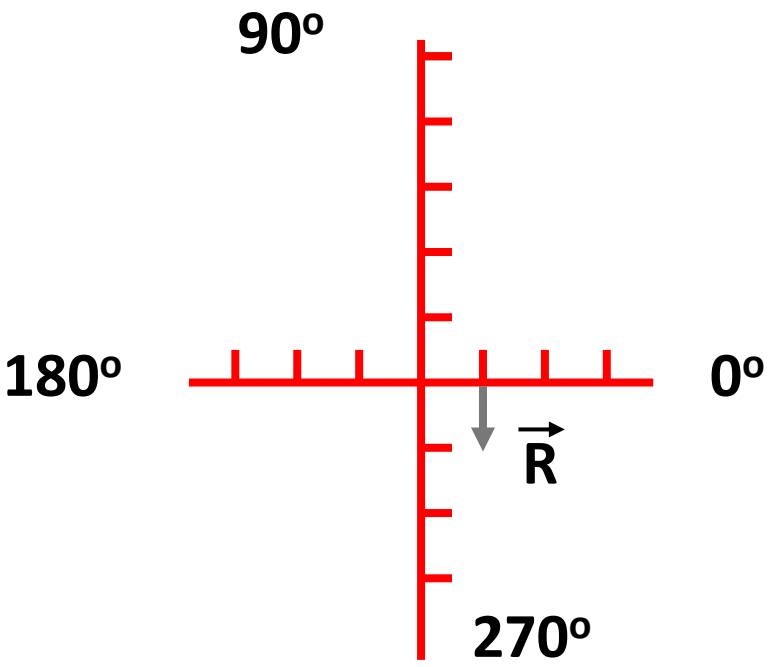

Example: Adding vectors in the opposite direction

- Vector $\vec{A}$ has a length of 2 and a direction of 90°
- Vector $\vec{B}$ has a length of 3 and a direction of 270^0

Answer Question 8

PJM State & Member Training Dept.

Question 8

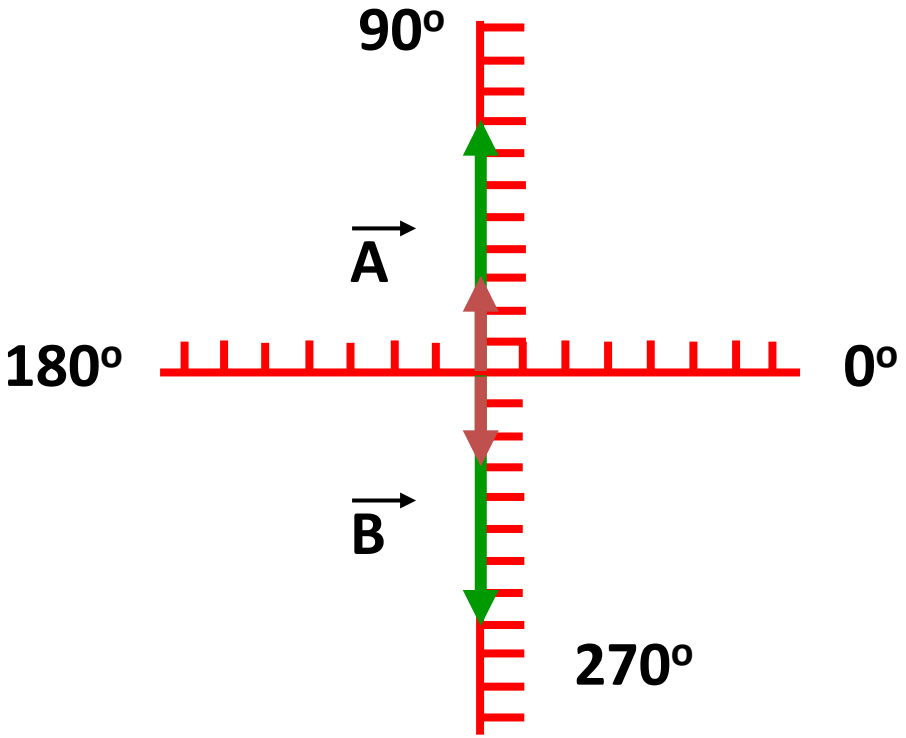

Two vectors, $\vec{A}$ and $\vec{B}$, are added to give a resultant vector, $\vec{R}$. The magnitudes are 3 and 8 meters, respectively, but the vectors can have any orientation. What is the maximum and minimum possible values for the magnitude of $\vec{R}$?

Maximum: 3+8=11

Minimum: (-3)+(-8)=(-11)

Vectors

- Subtraction of one vector from another is carried out in a way that depends on the following:

  When a vector is multiplied by -1, the magnitude of the vector remains the same, but the direction of the vector is reversed

- Vector subtraction is carried out exactly like vector addition except that one of the vectors added is multiplied by the scalar factor of -1

Vectors

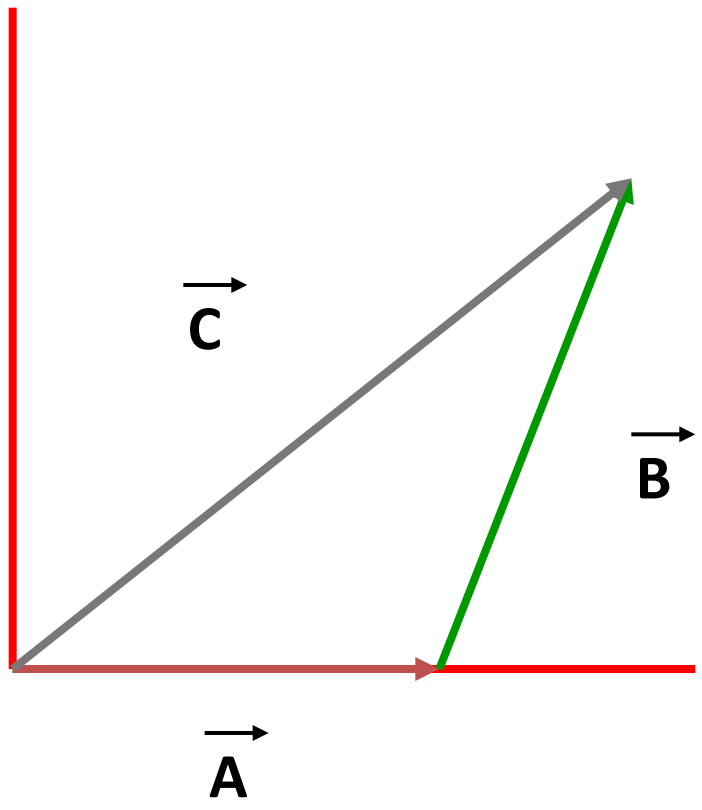

$$\vec{C} = \vec{A} + \vec{B}$$

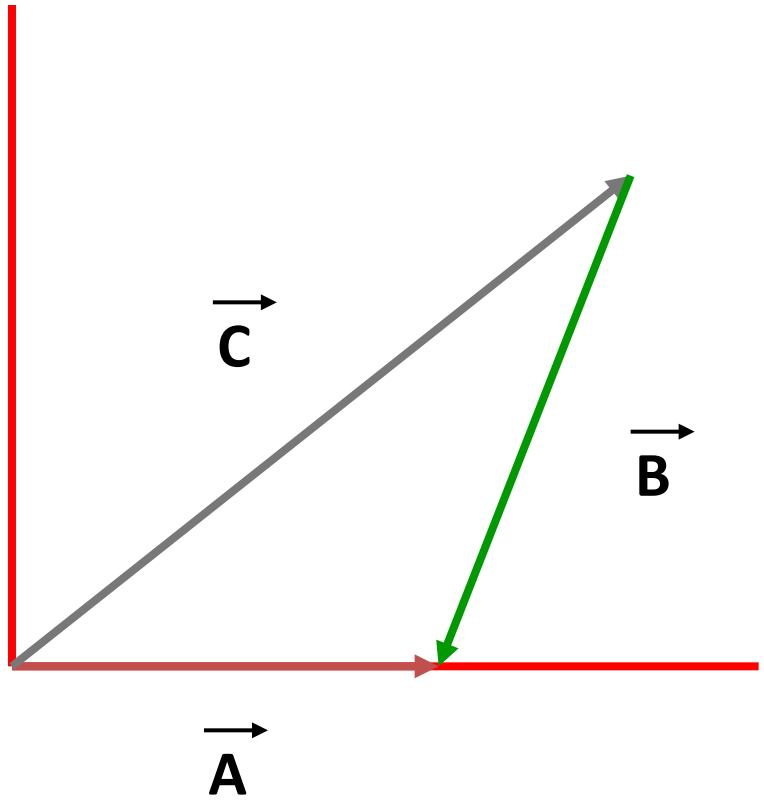

$$\vec{A} = \vec{C} + (-\vec{B})$$

Vectors

- If the magnitude and direction of a vector is known, it is possible to find the components of the vector
- The process is called “resolving the vector into its components”
- If the vector components are perpendicular and form a right triangle, the process can be carried out with the aid of trigonometry

Vectors

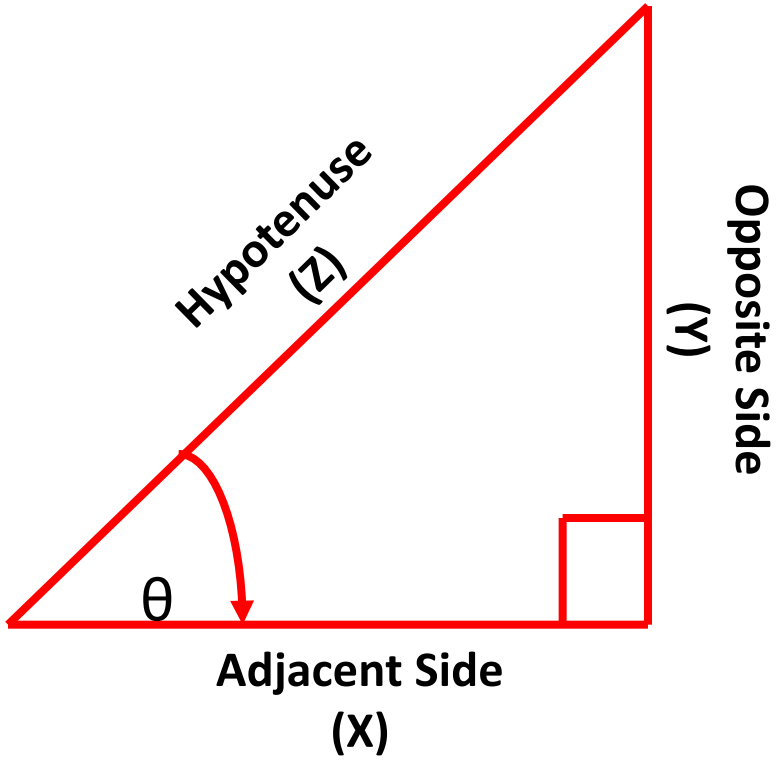

- To calculate the sum of two or more vectors using their components (x and y) in the vertical and horizontal directions, trigonometry is used

Vectors

- The Pythagorean Theorem is a special relationship that exists in any triangle and describes the relationship between the lengths of the sides of a right triangle

$$z^2 = x^2 + y^2$$

- Three basic trigonometric functions defined by a right triangle are:

$\sin\theta = y/z$ = opposite side/hypotenuse

$\cos\theta = x/z$ = adjacent side/hypotenuse

$\tan\theta = y/x$ = opposite side/adjacent side

$\tan\theta = \sin\theta/\cos\theta$

Vectors

- To find theta, the inverse of the trigonometric function must be used

$$\theta = \sin^{-1} y/z$$

$$\theta = \cos^{-1} x/z$$

$$\theta = \tan^{-1} y/x$$

- When adding vectors, magnitude is found by:

$$\vec{R} = \sqrt{(\vec{R_x})^2 + (\vec{R_y})^2}$$

- The direction of the resultant, R, is found by:

$$\theta = \sin^{-1} (R_y/R)$$

Vectors

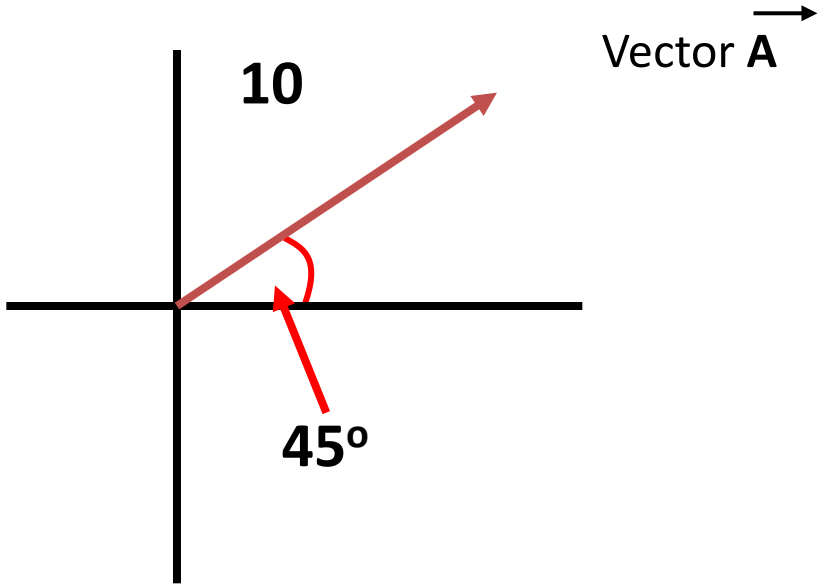

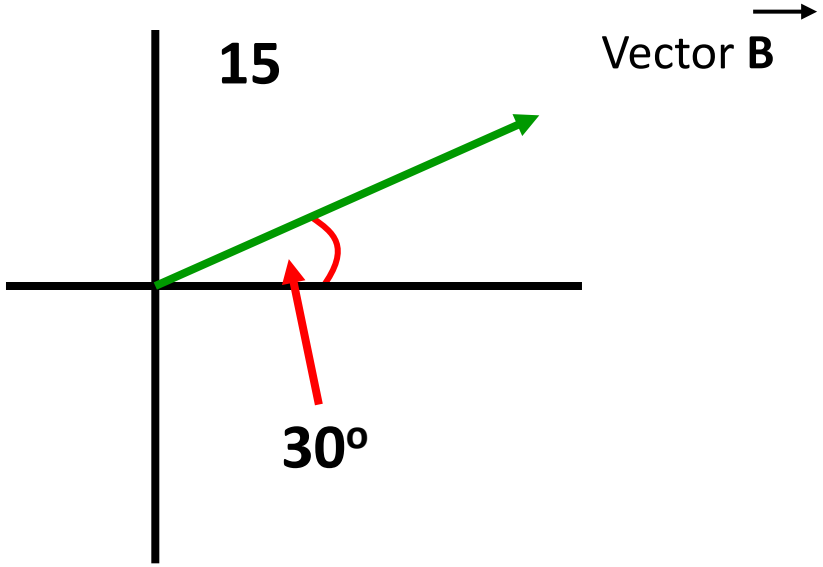

- Vectors can be added either in the same direction or in opposite directions

Vectors

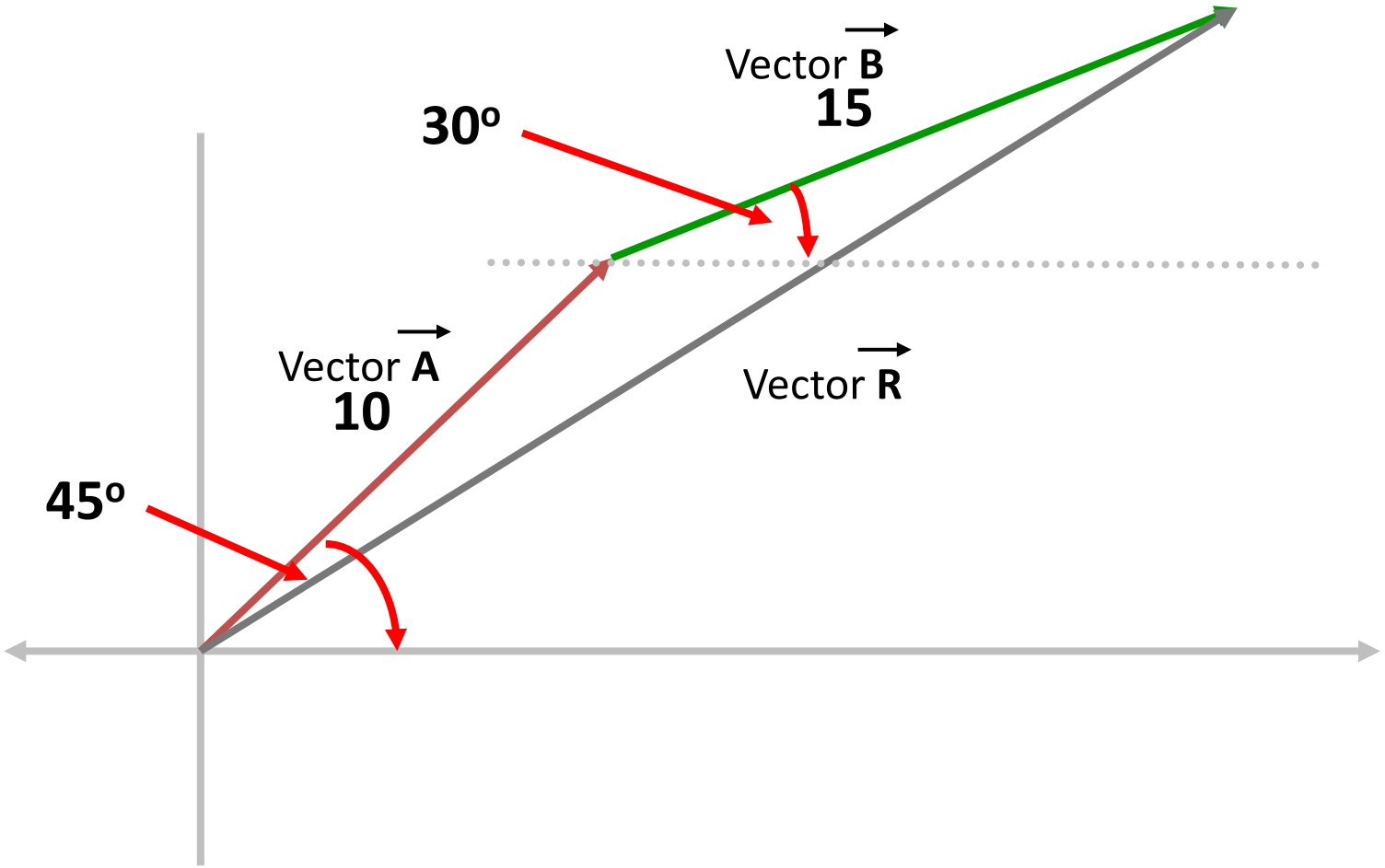

Adding vectors:

Vectors

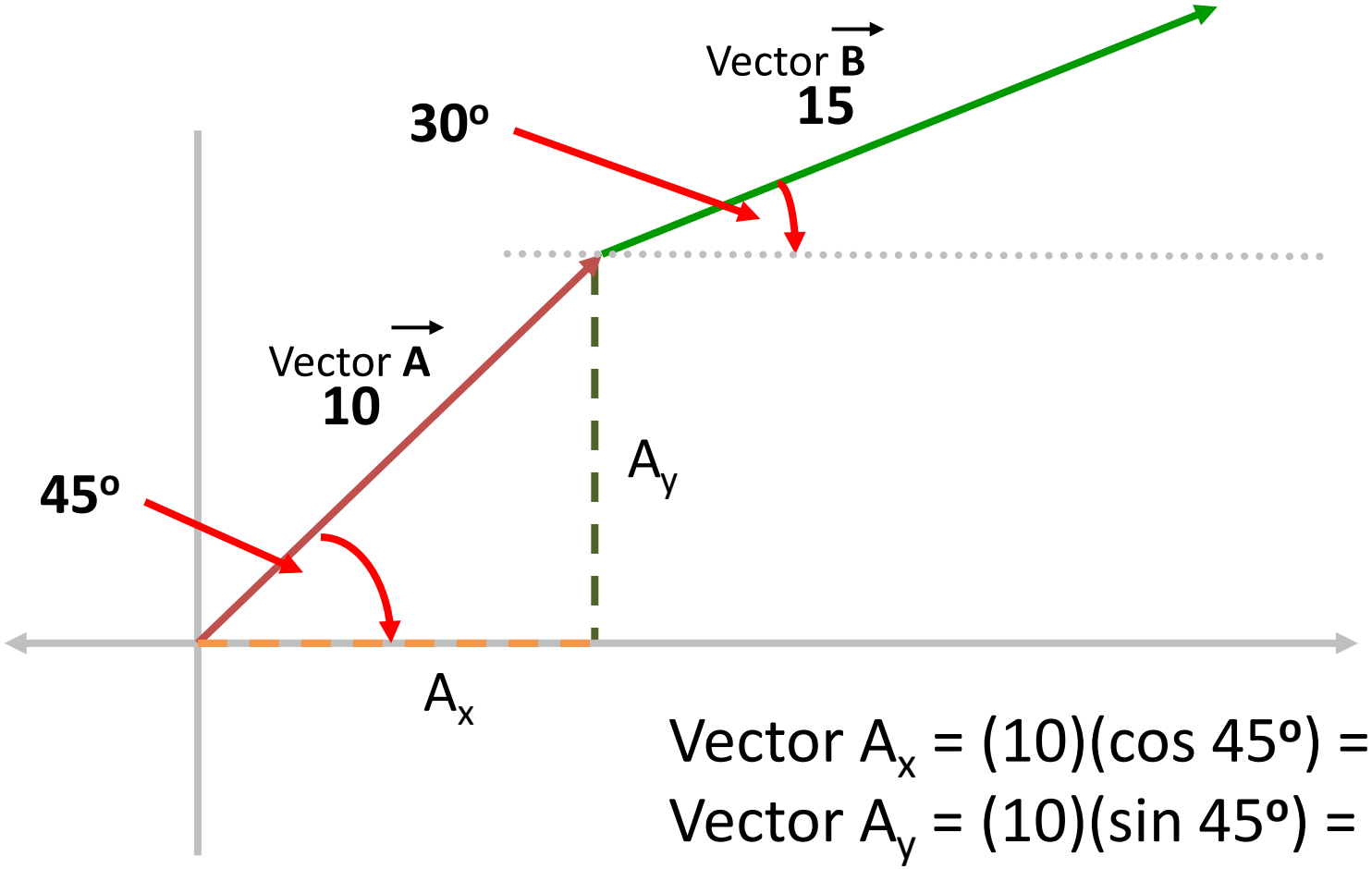

Vector A_x = (10)(cos 45º) = 7.07

Vector A_y = (10)(sin 45º) = 7.07

Vectors

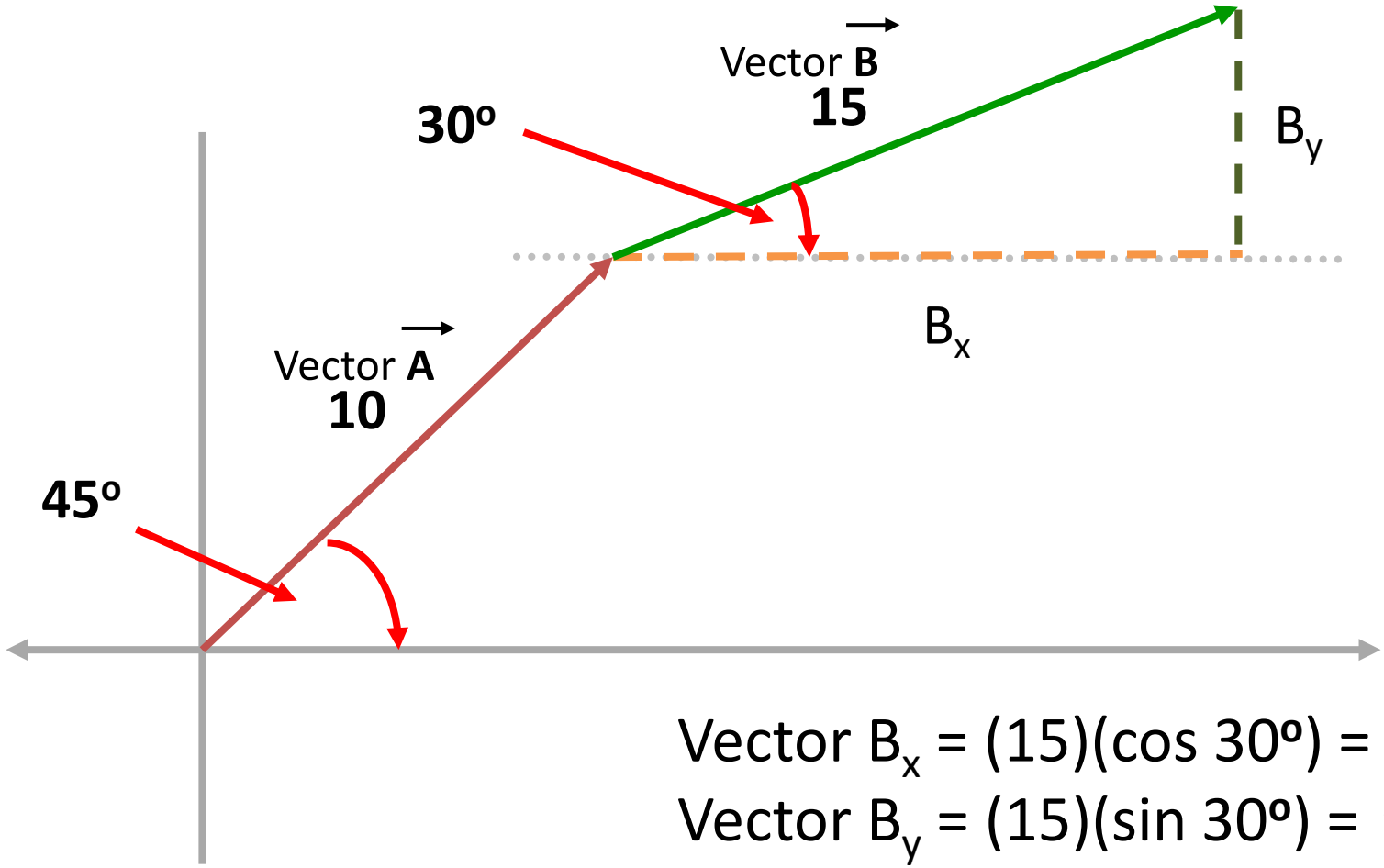

Vector B_x = (15)(cos 30º) = 12.99

Vector B_y = (15)(sin 30º) = 7.5

Vectors

Determine the resulting vectors, R_x and R_y:

$$\vec{R}_x = \vec{A}_x + \vec{B}_x$$

$$\vec{R}_x = 7.07 + 12.99$$

$$\vec{R}_x = 20.06$$

$$\vec{R}_y = \vec{A}_y + \vec{B}_y$$

$$\vec{R}_y = 7.07 + 7.5$$

$$\vec{R}_y = 14.57$$

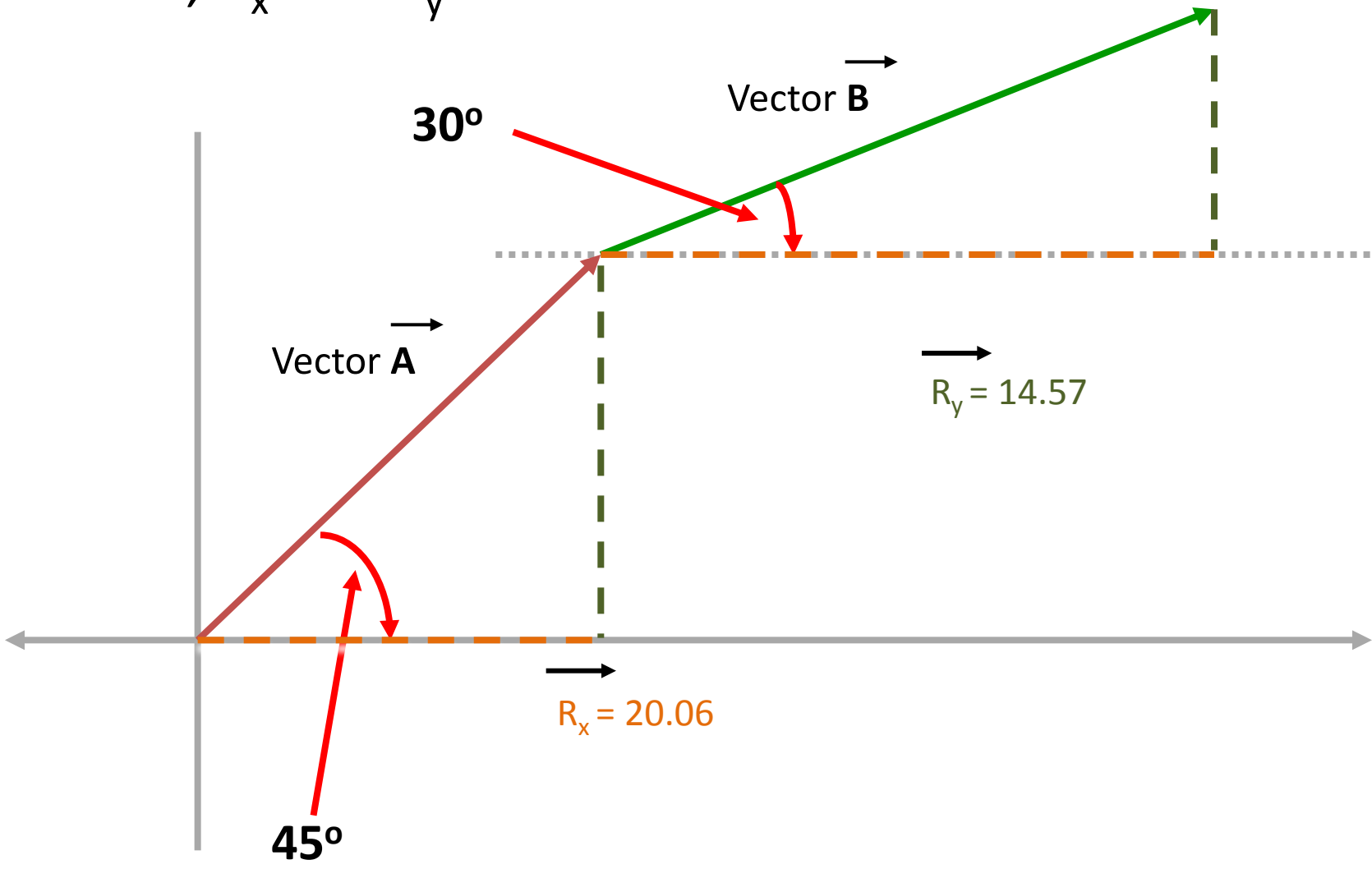

Vectors

$$\vec{R} = \sqrt{\vec{R}_x^2 + \vec{R}_y^2}$$

$$\vec{R} = \sqrt{20.06^2 + 14.57^2}$$

$$\vec{R} = \sqrt{614.7}$$

$$\vec{R} = 24.79$$

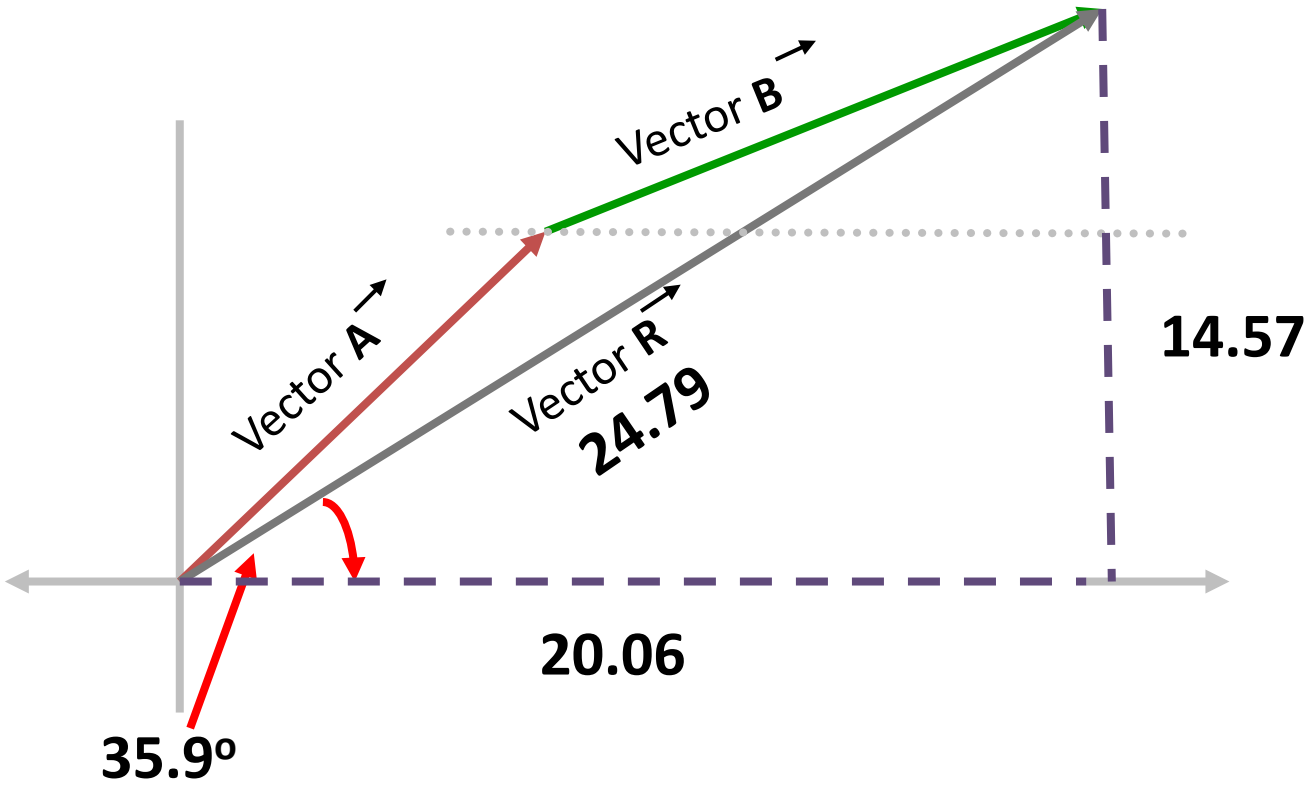

$$\theta = \sin^{-1}\left(\frac{R_y}{R}\right)$$

$$\theta = \sin^{-1}\left(\frac{14.57}{24.79}\right)$$

$$\theta = \sin^{-1}(.587)$$

$$\theta = 35.9°$$

Vectors

- Polar notation expresses a vector in terms of both a magnitude and a direction, such as:

where:

M ∠ °

M is the magnitude of the vector
° is the direction in degrees

Example:

Vector with a magnitude of 10 and a direction of -40 degrees 10 ∠ -40°

Vectors

- Multiplication in polar notation:

  Multiply the magnitudes/add the angles

  $(50 \angle 25^o)(25 \angle 30^o) = 1250 \angle 55^o$

- Division in polar notation:

  Divide the magnitudes/subtract the angles

  $$\frac{(50 \angle 25^o)}{(25 \angle 30^o)} = 2 \angle -5^o$$

Answer Question 9

PJM State & Member Training Dept.

Question 9

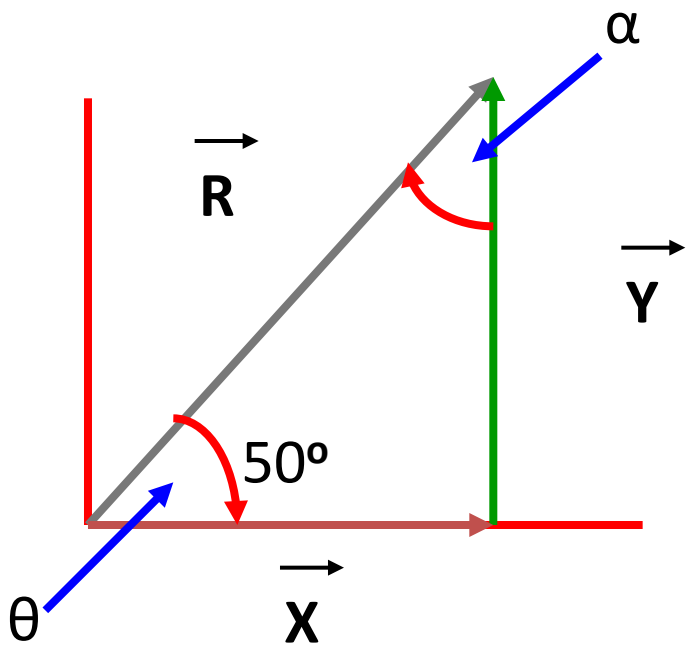

A displacement vector $\vec{R}$ has a magnitude of $\vec{R}$ = 175 m and points at an angle of 50° relative to the x-axis. Find the x and y components of this vector?

Question 9

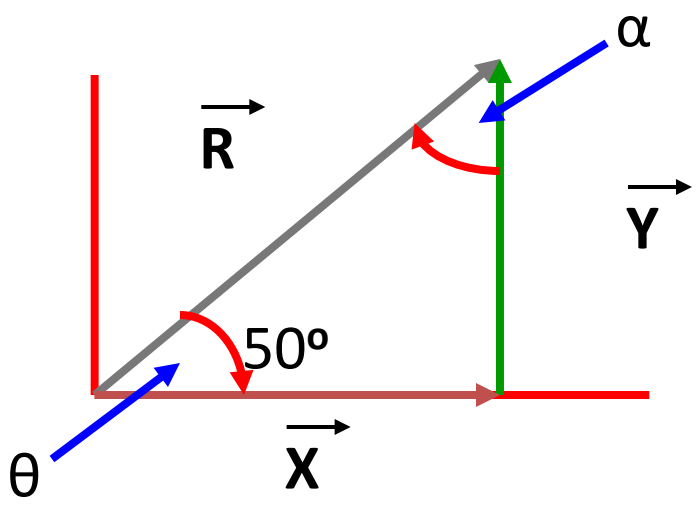

$$\sin\theta = \frac{O}{H} = \frac{Y}{R}$$

$$\sin 50° = \frac{Y}{175m}$$

$$Y = (175m)\sin 50° = 134.06m$$

$$X = \sqrt{H^2 - O^2} = \sqrt{R^2 - Y^2}$$

$$X = \sqrt{175m^2 - 134.06m^2} = \sqrt{12652.92m^2} = 112.5m$$

Summary

- Discussed the different components of Right Triangles
- Reviewed the basics of Trigonometry
- Computed different Per-Unit Quantities
- Characterized the two components of Vectors

Questions?

PJM Client Management & Services
Telephone: (610) 666-8980
Toll Free Telephone: (866) 400-8980
Website: www.pjm.com

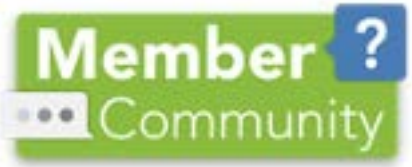

The Member Community is PJM's self-service portal for members to search for answers to their questions or to track and/or open cases with Client Management & Services